Math 60, Sections 4.3 and 4.4 Group Activity Name:_____

Section 4.3 Rates of Change

Modeling Data with Two Variables

1.

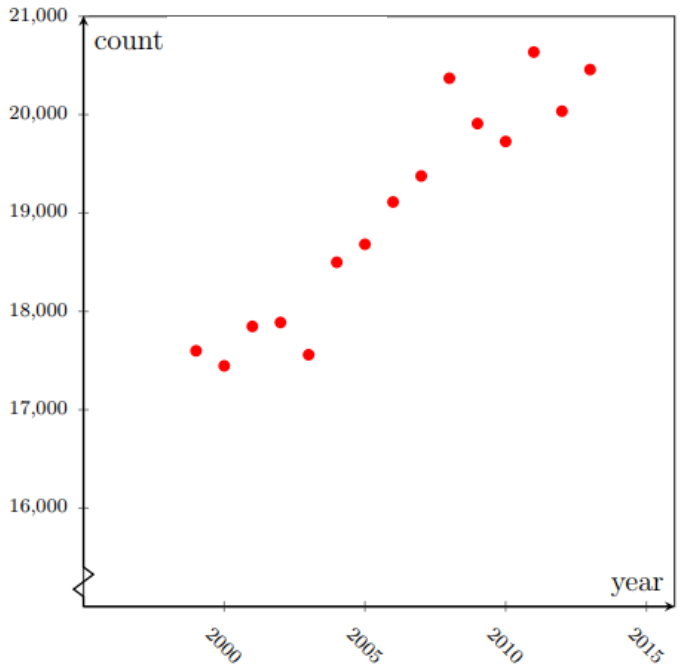

FIGURE 2. Invasive Cancer Incidents from 1999 through 2013

Use the data in Table 1 and Figure 2 that shows incidents of invasive cancer reported in Oregon from 1999 to 2013 to answer each question.

TABLE 1. Raw Data

Year	Incidents
1999	17599
2000	17446
2001	17847
2002	17887
2003	17559
2004	18499
2005	18682
2006	19112
2007	19376
2008	20370
2009	19909
2010	19727
2011	20636
2012	20035
2013	20458

a. State the data values for the years 1999 and 2000. What was the rate of change in that year?

b. State the data values for the years 1999 and 2009. What was the rate of change during that time?

Patterns in Tables

2. Identify the pattern in each table below. In other words how could y be calculated given x? Write an equation in the form $y = \ldots$. Then find the rate of change if it is constant.

a.

x	y
-2	14
-1	7
0	0
1	-7
2	-14
3	-21

Equation:

Rate of Change:

b.

x	y
-2	-1
-1	1
0	3
1	5
2	7
3	9

Equation:

Rate of Change:

c.

x	y
-2	-8
-1	-1
0	0
1	1
2	8
3	27

Equation:

Rate of Change:

d.

x	y
-20	-18
-10	-8
0	-2
10	8
20	18
30	28

Equation:

Rate of Change:

Section 4.4 Slope

3. Find the slope of each line using its graph.

a.

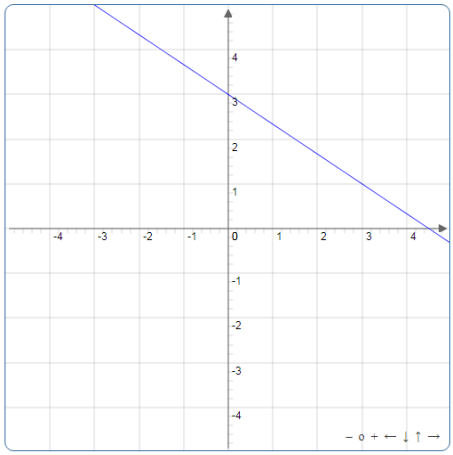

b.

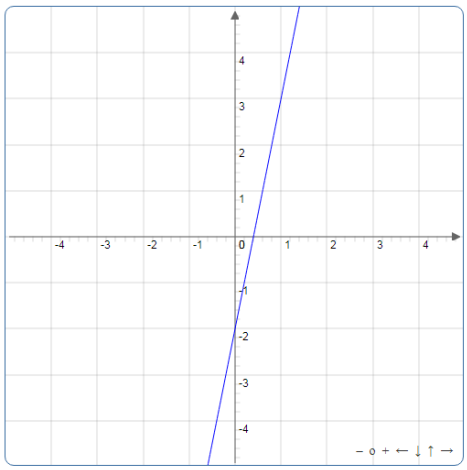

4. Find the slope of each line again, using the formula.

$$m = \frac{rise}{run} = \frac{y_2 - y_1}{x_2 - x_1}$$

a. $(0,3)$ and $(3,1)$

b. $(0,-2)$ and $(1,3)$

5. Find the slope of each line using its graph.

a.

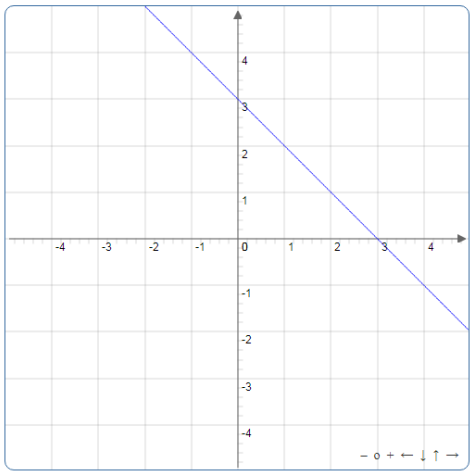

b.

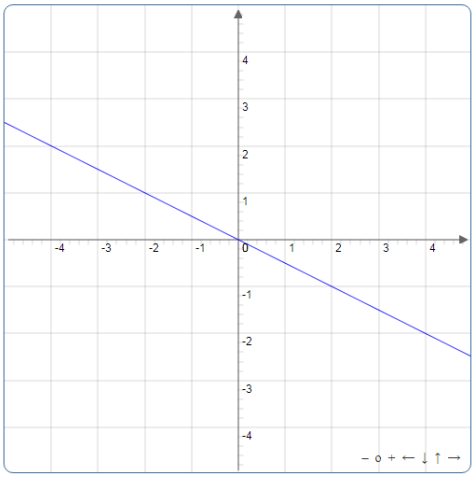

6. Find the slope of each line again. Write the down the coordinates and use the slope formula.

$$m = \frac{rise}{run} = \frac{y_2 - y_1}{x_2 - x_1}$$

a.

b.

More Practice

7. Find the slope of each line using its graph.

a.

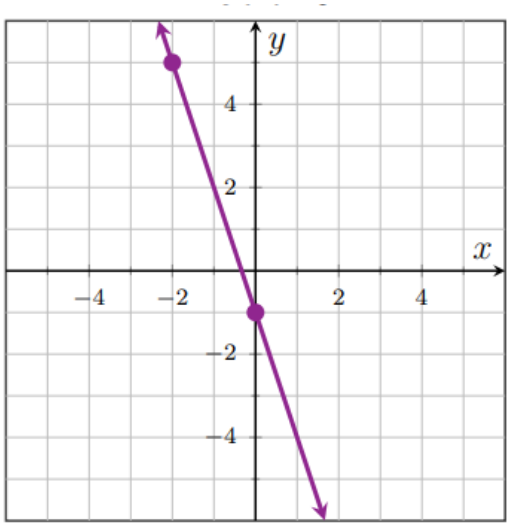

b.

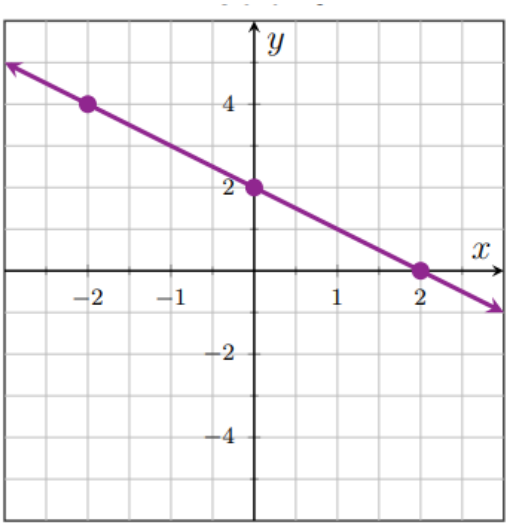

8. Without graphing, find the slope of the line between each pair of points.

a. $(1,-3)$ and $(-1,-5)$

b. $(1,-9)$ and $(7,11)$

c. $(-6,1)$ and $(-6,-1)$

d. $(-3,-2)$ and $(4,-2)$

9.

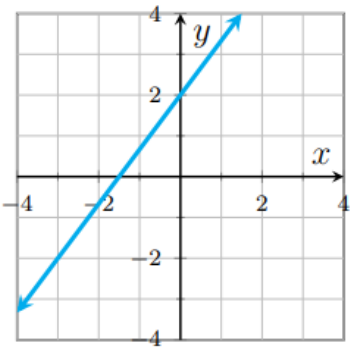

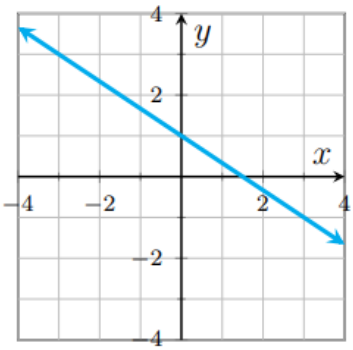

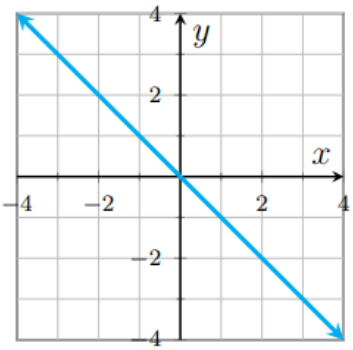

Identify two points on each line and find the slope.

10. Without graphing, find the slope of the line between each pair of points.

a. $(2,1)$ and $(3,4)$

b. $(3,1)$ and $(-1,1)$

c. $(6,-4)$ and $(4,-2)$

d. $(-4,5)$ and $(-4,3)$